Name _____ Date _____

Comparing Whole Numbers

Explore Activity Sheet

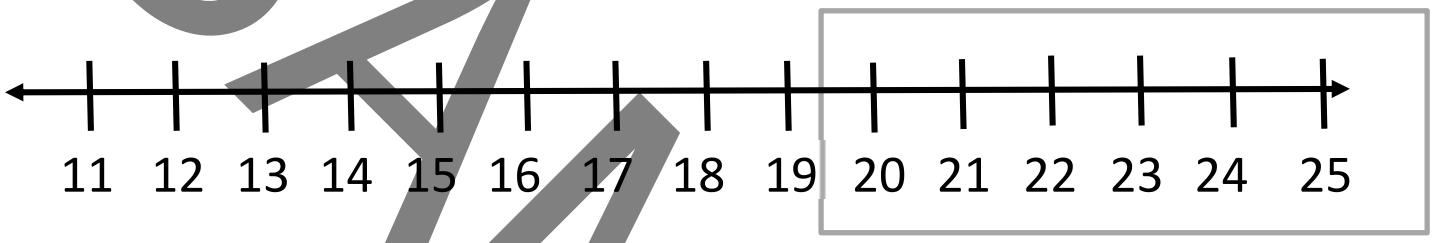

Put a ● on the number line for each number.

15 22 14 11 23

1. Which numbers are in the gray box?

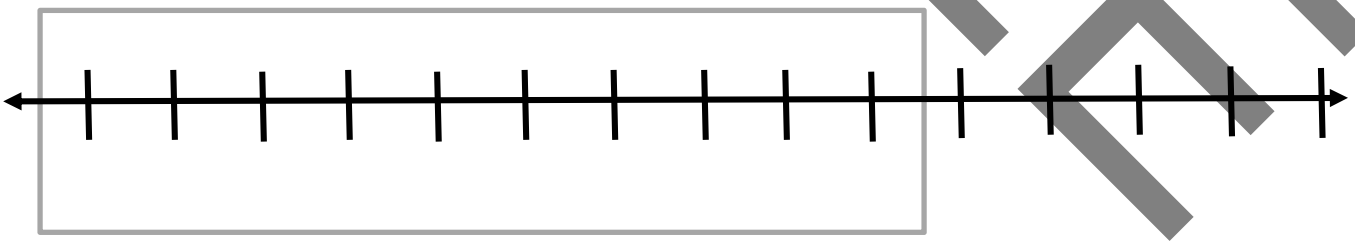

Put a ● on the number line for each number.

91 103 97 101 93

2. Which numbers are in the gray box?

SAMPLE

© Cosenza & Associates, LLC. All rights reserved.

Name _____ Date _____

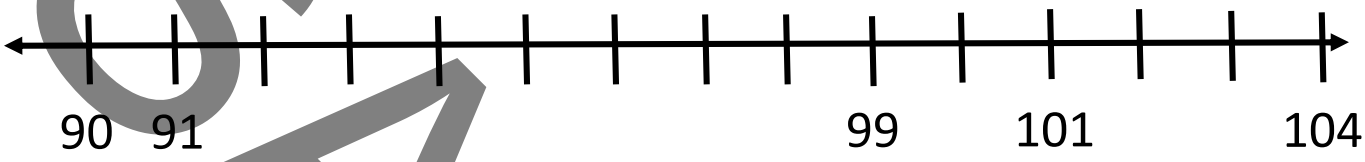

Put a ● on the number line for each number.

102	93	98	100	95

3. Put an X where **89** would go on this number line.

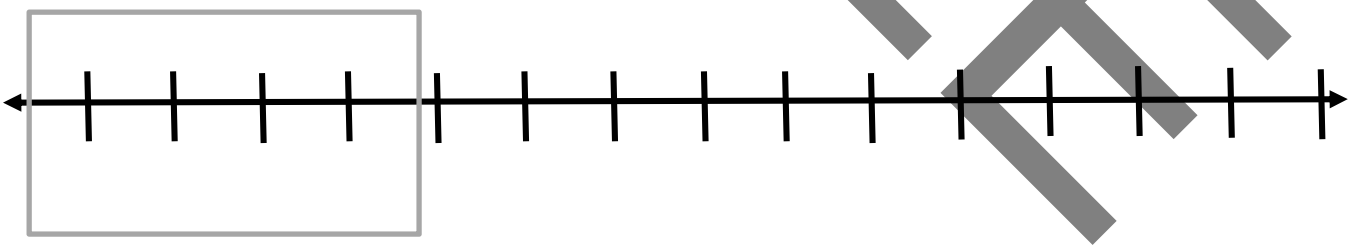

Put numbers and a ● on the number line for each number.

110	106	117	120	108

4. Which numbers go in the gray box?

SAMPLE

© Cosenza & Associates, LLC. All rights reserved.

Name _____ Date _____

Put these numbers in order. Use the 0-99 chart or a number line to help you.

5. 11 7 12 _____ _____ _____

6. 62 53 68 _____ _____ _____

7. 101 117 111 _____ _____ _____

8. Cal has 8 pennies. Bry has 12 pennies. Sally has 11 pennies. Circle the one that shows the numbers in order from east to greatest?

   11, 7, 12

   12, 11, 7

   7, 11, 12

9. Dani just had a birthday. She is between 4 and 7 years old. Circle how old Dani could be.

   3 5 8

SAMPLE

© Cosenza & Associates, LLC. All rights reserved.